Addition With Tape Diagram

Name:

Solve each problem.

1) At the zoo Katie took 49 pictures. If her sister took another 36 pictures, how many did they take total?

2) A clown gave away 16 balloons to girls and 37 balloons to boys. How many balloons did he give away total?

3) At the arcade Adam had won 20 tickets. Later he won 10 more tickets. How many tickets did Adam have total?

4) A store sold 20 cold drinks and 28 hot drinks. How many drinks did they sell total?

5) For Halloween Dave got 41 ounces of candy and Bianca got 10 ounces of candy. What is the combined weight they received?

6) There were 15 people in line at lunch when 18 more got in line. How many people were there total in line?

7) For a party Sam spent 15 dollars on food and 38 dollars on drinks. How much did Sam spend total?

Answers

1. _____
2. _____
3. _____
4. _____
5. _____
6. _____
7. _____

1-7	86	71	57	43	29	14	0

Addition With Tape Diagram

Name: **Answer Key**

Solve each problem.

1)

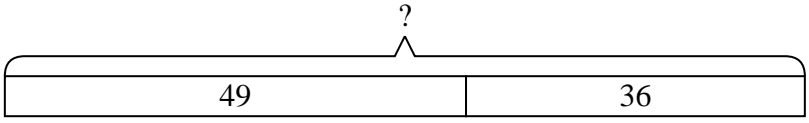

At the zoo Katie took 49 pictures. If her sister took another 36 pictures, how many did they take total?

2)

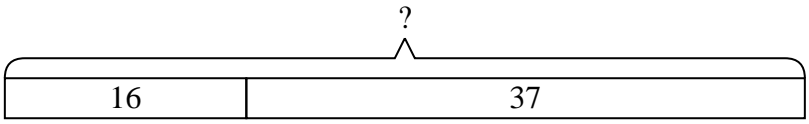

A clown gave away 16 balloons to girls and 37 balloons to boys. How many balloons did he give away total?

3)

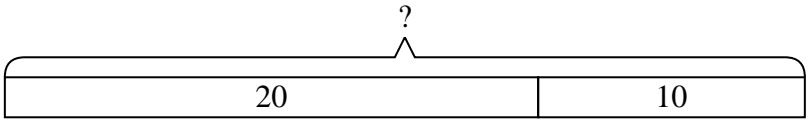

At the arcade Adam had won 20 tickets. Later he won 10 more tickets. How many tickets did Adam have total?

4)

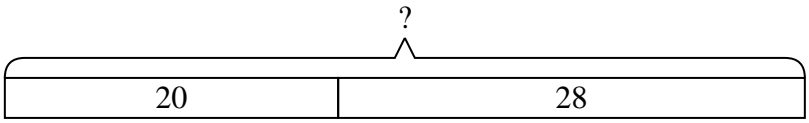

A store sold 20 cold drinks and 28 hot drinks. How many drinks did they sell total?

5)

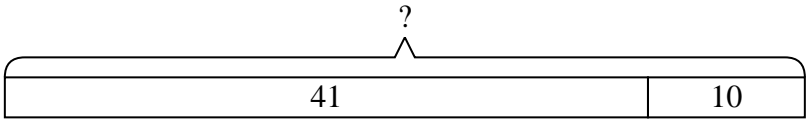

For Halloween Dave got 41 ounces of candy and Bianca got 10 ounces of candy. What is the combined weight they received?

6)

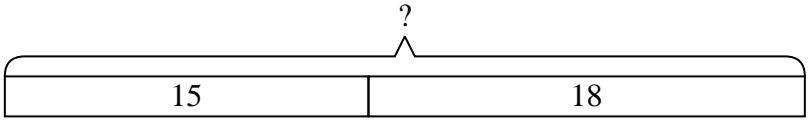

There were 15 people in line at lunch when 18 more got in line. How many people were there total in line?

7)

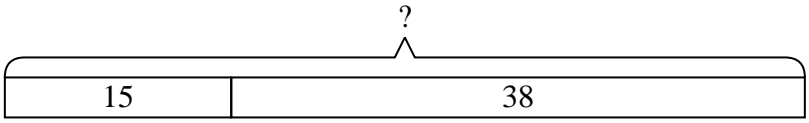

For a party Sam spent 15 dollars on food and 38 dollars on drinks. How much did Sam spend total?

Answers

1. **85**
2. **53**
3. **30**
4. **48**
5. **51**
6. **33**
7. **53**